Chapter 12

School-Home Letter

Dear Family,

During the next few weeks, our math class will be learning about customary and metric units of length, weight/mass, and liquid volume. We will also find elapsed time and learn to compute with mixed measures.

You can expect to see homework on how to use measurement benchmarks and how to compare units.

Here is a sample of how your child will be taught to compare sizes of metric units of length.

Vocabulary

decimeter (dm) A metric unit for measuring length or distance

fluid ounce (fl oz) A customary unit for measuring liquid volume

line plot A graph that shows the frequency of data along a number line

second A small unit of time

MODEL Compare the Relative Size of Centimeters and Millimeters

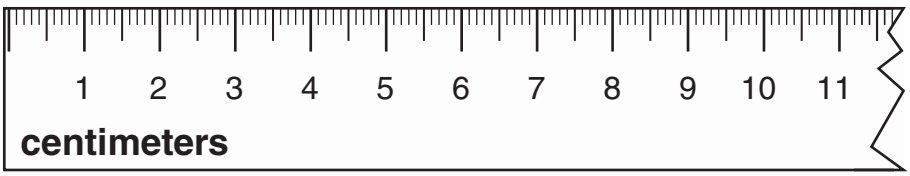

Look at a centimeter ruler.

Each labeled mark on the ruler is 1 centimeter.
The small marks between centimeters are millimeters.
1 centimeter = 10 millimeters

1 centimeter is 10 times as long as 1 millimeter.

1 millimeter is $\frac{1}{10}$ or 0.1 of a centimeter.

Tips

Estimating Measures

Use benchmarks to help you estimate measures. For example, the width of your finger is about 1 centimeter.

Activity

Have your child commit basic customary and metric units of measure to memory. Work together to make flash cards with measurement units, and have your child practice relating and comparing units. Use daily activities, such as meals and cooking, as opportunities for practice. For example, "If you start with 1 quart of juice and drink 3 cups, how many cups of juice are left?"

© Houghton Mifflin Harcourt Publishing Company

Capítulo 12

Carta para la casa

Vocabulario

decimetro (dm) Una unidad métrica que se usa para medir longitud o distancia

onza fluida (fl oz) Una unidad usual para medir el volumen líquido

diagrama de puntos Una gráfica que muestra la frecuencia de los datos a lo largo de una recta numérica

segundo Una unidad pequeña de tiempo

Querida familia,

Durante las próxima semanas, en la clase de matemáticas aprenderemos las unidades usuales y métricas de longitud, peso/masa y volumen líquido. También aprenderemos a hallar el tiempo transcurrido y a calcular con medidas mixtas.

Llevaré a la casa tareas con actividades para aprender a usar puntos de referencia para medir y a comparar unidades.

Este es un ejemplo de la manera como aprenderemos a comparar los tamaños de las unidades métricas de longitud.

MODELO Comparar el tamaño relativo de centímetros y milímetros

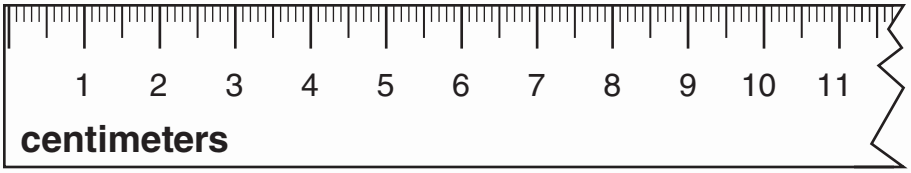

Observa la regla dividida en centímetros.

Pistas

Estimar medidas

Usa puntos de referencia para estimar medidas. Por ejemplo, tu dedo mide alrededor de 1 centímetro de ancho.

Cada marca señalada en la regla es de 1 centímetro. Las marcas pequeñas entre los centímetros son milímetros. 1 centímetro = 10 milímetros

1 centímetro mide 10 veces más que 1 milímetro.

1 milímetro mide $\frac{1}{10}$ o 0.1 de un centímetro.

Actividad

Pida a su hijo o hija que memorice las unidades básicas usuales y métricas de medida. Trabajen juntos para hacer tarjetas nemotécnicas con las unidades de medida, y pídale que relacione y compare unidades. Aproveche las actividades cotidianas, como las comidas o la cocina, para practicar. Por ejemplo, “Si comienzas con 1 cuarto de jugo y te bebes 3 tazas, ¿cuántas tazas de jugo quedan?”

© Houghton Mifflin Harcourt Publishing Company

Name _____

Measurement Benchmarks

COMMON CORE STANDARD—4.MD.1
Solve problems involving measurement and conversion of measurements from a larger unit to a smaller unit.

Use benchmarks to choose the customary unit you would use to measure each.

1. height of a computer
   foot
2. weight of a table
   pound
3. length of a semi-truck
   yard
4. the amount of liquid a bathtub holds
   gallon

Customary Units	
ounce	yard
pound	mile
inch	gallon
foot	cup

Use benchmarks to choose the metric unit you would use to measure each.

5. mass of a grasshopper
   gram
6. the amount of liquid a water bottle holds
   liter
7. length of a soccer field
   meter
8. length of a pencil
   centimeter

Metric Units	
milliliter	centimeter
liter	meter
gram	kilometer
kilogram	

Circle the better estimate.

9. mass of a chicken egg
   (50 grams) 50 kilograms
10. length of a car
    12 miles (12 feet)
11. amount of liquid a drinking glass holds
    (8 ounces) 8 quarts

Complete the sentence. Write *more* or *less*.

12. A camera has a length of more than one centimeter.
13. A bowling ball weighs more than one pound.

Problem Solving Real World

14. What is the better estimate for the mass of a textbook, 1 gram or 1 kilogram?
    1 kilogram
15. What is the better estimate for the height of a desk, 1 meter or 1 kilometer?
    1 meter

© Houghton Mifflin Harcourt Publishing Company

Lesson Check (4.MD.1)

1. What unit would be best to use for measuring the weight of a stapler?

ounces

2. Which is the best estimate for the length of a car?

Possible answer: 4 meters

Spiral Review (4.NF.4c, 4.NF.6, 4.MD.5a, 4.MD.5b, 4.G.2)

3. Bart practices his trumpet $1\frac{1}{4}$ hours each day. How many hours will he practice in 6 days?

Possible answer: $7\frac{2}{4}$ hours

4. Millie collected 100 stamps from different countries. Thirty-two of the stamps are from countries in Africa. What is $\frac{32}{100}$ written as a decimal?

0.32

5. Diedre drew a quadrilateral with 4 right angles and opposite sides of the same length. What kind of polygon did Diedre draw?

Possible answer: rectangle or square

6. How many degrees are in an angle that turns through $\frac{1}{2}$ of a circle?

180°

© Houghton Mifflin Harcourt Publishing Company

Name _____

Customary Units of Length

Common Core Standard—4.MD.1
Solve problems involving measurement and conversion of measurements from a larger unit to a smaller unit.

Complete.

1. 3 feet = 36 inches Think: 1 foot = 12 inches, so 3 feet = 3 = 12 inches, or 36 inches

2. 2 yards = 6 feet
3. 8 feet = 96 inches
4. 7 yards = 21 feet

5. 4 feet = 48 inches
6. 15 yards = 45 feet
7. 10 feet = 120 inches

Compare using <, >, or =.

8. 3 yards < 10 feet
9. 5 feet = 60 inches
10. 8 yards > 20 feet

11. 3 feet > 10 inches
12. 3 yards < 21 feet
13. 6 feet = 72 inches

Problem Solving Real World

14. Carla has two lengths of ribbon. One ribbon is 2 feet long. The other ribbon is 30 inches long. Which length of ribbon is longer? **Explain.**

30 inches is longer; 2 feet is 24 inches, which is shorter than 30 inches.

15. A football player gained 2 yards on one play. On the next play, he gained 5 feet. Was his gain greater on the first play or the second play? **Explain.**

The first play; 2 yards is equal to 6 feet, which is greater than 5 feet.

© Houghton Mifflin Harcourt Publishing Company

Lesson Check (4.MD.1)

1. Marta has 14 feet of wire to use to make necklaces. She needs to know the length in inches so she can determine how many necklaces to make. How many inches of wire does Marta have?

168 inches

2. Jarod bought 8 yards of ribbon. He needs 200 inches to use to make curtains. How many inches of ribbon does he have?

288 inches

Spiral Review (4.NF.6, 4.MD.1, 4.MD.2, 4.MD.5a)

3.

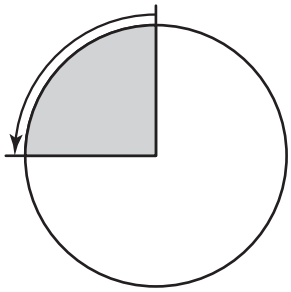

Describe the turn shown below. (Be sure to include both the size and direction of the turn in your answer.)

$\frac{1}{4}$ turn counterclockwise

4.

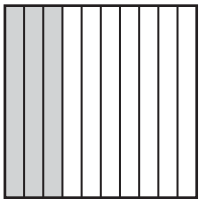

What decimal represents the shaded part of the model below?

0.3

5. Three sisters shared $3.60 equally. How much did each sister get?

$1.20

6. Which is the best estimate for the width of your index finger?

Possible answer: 1 centimeter

© Houghton Mifflin Harcourt Publishing Company

Name _____

Customary Units of Weight

Common Core Standard—4.MD.1
Solve problems involving measurement and conversion of measurements from a larger unit to a smaller unit.

Complete.

1. 5 pounds = 80 ounces

Think: 1 pound = 16 ounces, so
5 pounds = 5 × 16 ounces, or 80 ounces

2. 7 tons = 14,000 pounds
3. 2 pounds = 32 ounces
4. 3 tons = 6,000 pounds
5. 10 pounds = 160 ounces
6. 5 tons = 10,000 pounds
7. 7 pounds = 112 ounces

Compare using <, >, or =.

8. 8 pounds > 80 ounces
9. 1 ton > 100 pounds
10. 3 pounds < 50 ounces
11. 5 tons > 1,000 pounds
12. 16 pounds = 256 ounces
13. 8 tons = 16,000 pounds

Problem Solving Real World

14. A company that makes steel girders can produce 6 tons of girders in one day. How many pounds is this?

12,000 pounds

15. Larry's baby sister weighed 6 pounds at birth. How many ounces did the baby weigh?

96 ounces

© Houghton Mifflin Harcourt Publishing Company

Lesson Check (4.MD.1)

1. Ann bought 2 pounds of cheese to make lasagna. The recipe gives the amount of cheese needed in ounces. How many ounces of cheese did she buy?

32 ounces

2. A school bus weighs 7 tons. The weight limit for a bridge is given in pounds. What is this weight of the bus in pounds?

14,000 pounds

Spiral Review (4.NF.4c, 4.MD.1, 4.MD.7, 4.G.3)

3.

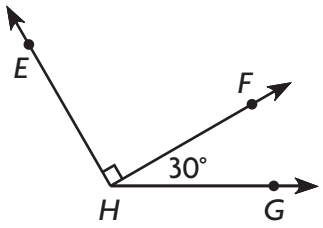

What is the measure of $\angle EHG$?

120°

4.

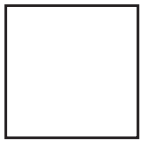

How many lines of symmetry does the square below have?

4

5. To make dough, Reba needs $2\frac{1}{2}$ cups of flour. How much flour does she need to make 5 batches of dough?

$12\frac{1}{2}$ cups

6. Judi's father is 6 feet tall. The minimum height to ride a rollercoaster is given in inches. How many inches tall is Judi's father?

72 inches

© Houghton Mifflin Harcourt Publishing Company

Name _____

Customary Units of Liquid Volume

Common Core Standard—4.MD.1
Solve problems involving measurement and conversion of measurements from a larger unit to a smaller unit.

Complete.

1. 6 gallons = 24 quarts

Think: 1 gallon = 4 quarts,
so 6 gallons = 6 × 4 quarts, or 24 quarts

2. 12 quarts = 24 pints
3. 6 cups = 48 fluid ounces
4. 9 pints = 18 cups
5. 10 quarts = 40 cups
6. 5 gallons = 40 pints
7. 3 gallons = 48 cups

Compare using <, >, or =.

8. 6 pints > 60 fluid ounces
9. 3 gallons < 30 quarts
10. 5 quarts = 20 cups
11. 6 cups < 12 pints
12. 8 quarts = 16 pints
13. 6 gallons < 96 pints

Problem Solving Real World

14. A chef makes $1\frac{1}{2}$ gallons of soup in a large pot. How many 1-cup servings can the chef get from this large pot of soup?

24 1-cup servings

15. Kendra's water bottle contains 2 quarts of water. She wants to add drink mix to it, but the directions for the drink mix give the amount of water in fluid ounces. How many fluid ounces are in her bottle?

64 fluid ounces

© Houghton Mifflin Harcourt Publishing Company

Lesson Check (4.MD.1)

1. Joshua drinks 8 cups of water a day. The recommended daily amount is given in fluid ounces. How many fluid ounces of water does he drink each day?

64 fluid ounces

2. A cafeteria used 5 gallons of milk in preparing lunch. How many 1-quart containers of milk did the cafeteria use?

20 1-quart containers

Spiral Review (4.NF.4a, 4.NF.6, 4.MD.1, 4.G.1)

3. Roy uses $\frac{1}{4}$ cup of batter for each muffin. Make a list to show the amounts of batter he will use depending on the number of muffins he makes.

Possible answer:
$\frac{1}{4}, \frac{2}{4}, \frac{3}{4}, \frac{4}{4}, \frac{5}{4}$

4. Beth has $\frac{7}{100}$ of a dollar. What is the amount of money Beth has?

$0.07

5.

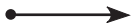

Name the figure that Enrico drew below.

a ray

6. A hippopotamus weighs 4 tons. Feeding instructions are given for weights in pounds. How many pounds does the hippopotamus weigh?

8,000 pounds

© Houghton Mifflin Harcourt Publishing Company

Name _____

Line Plots

COMMON CORE STANDARD—4.MD.4
Represent and interpret data.

1.

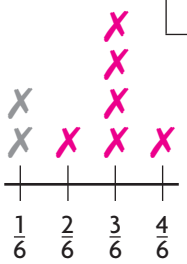

Some students compared the time they spend riding the school bus. Complete the tally table and line plot to show the data.

Time Spent on School Bus (in hours)

$\frac{1}{6}, \frac{3}{6}, \frac{4}{6}, \frac{2}{6}, \frac{3}{6}, \frac{1}{6}, \frac{3}{6}, \frac{3}{6}$

Time Spent on School Bus	
Time (in hours)	Tally
$\frac{1}{6}$	| |
$\frac{2}{6}$	|
$\frac{3}{6}$	| | | |
$\frac{4}{6}$	|

Time Spent on School Bus (in hours)

Use your line plot for 2 and 3.

2. How many students compared times? 8

3. What is the difference between the longest time and shortest time students spent riding the bus? $\frac{3}{6}$ hour

Problem Solving Real World

For 4–5, make a tally table on a separate sheet of paper. Make a line plot in the space below the problem.

4.

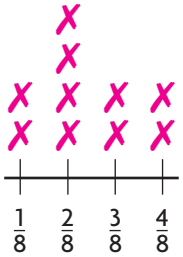

Milk Drunk at Lunch (in quarts)

$\frac{1}{8}, \frac{2}{8}, \frac{2}{8}, \frac{4}{8}, \frac{1}{8}, \frac{3}{8}, \frac{4}{8}, \frac{2}{8}, \frac{3}{8}, \frac{2}{8}$

Milk Drunk at Lunch (in quarts)

5.

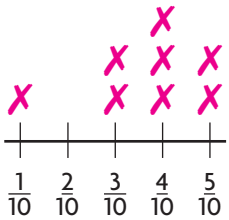

Distance Between Stops for a Rural Mail Carrier (in miles)

$\frac{3}{10}, \frac{4}{10}, \frac{5}{10}, \frac{1}{10}, \frac{5}{10}, \frac{4}{10}, \frac{4}{10}, \frac{3}{10}$

Distance Between Stops for a Rural Mail Carrier (in miles)

© Houghton Mifflin Harcourt Publishing Company

Lesson Check (4.MD.4)

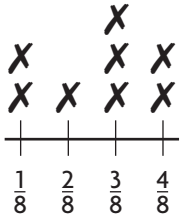

Use the line plot for 1 and 2.

1. How many students were reading during study time?

8 students

2. What is the difference between the longest time and shortest time spent reading?

$\frac{3}{8}$ hour

Time Spent Reading During Study Time (in hours)

Spiral Review (4.NF.5, 4.MD.1)

3. Bridget is allowed to play on-line games for $\frac{75}{100}$ of an hour each day. Write this fraction as a decimal.

0.75

4. Bobby's collection of sports cards has $\frac{3}{10}$ baseball cards and $\frac{39}{100}$ football cards. The rest are soccer cards. What fraction of Bobby's sports cards are baseball or football cards?

$\frac{69}{100}$

5. Jeremy gives his horse 12 gallons of water each day. How many 1-quart pails of water is that?

48 1-quart pails

6. An iguana at a pet store is 5 feet long. Measurements for iguana cages are given in inches. How many inches long is the iguana?

60 inches

© Houghton Mifflin Harcourt Publishing Company

Name _____

Metric Units of Length

COMMON CORE STANDARD—4.MD.1
Solve problems involving measurement and conversion of measurements from a larger unit to a smaller unit.

Complete.

1. 4 meters = 400 centimeters

Think: 1 meter = 100 centimeters, so 4 meters = 4 × 100 centimeters, or 400 centimeters

2. 8 centimeters = 80 millimeters
3. 5 meters = 50 decimeters
4. 9 meters = 9,000 millimeters
5. 7 meters = 700 centimeters

Compare using <, >, or =.

6. 8 meters > 80 centimeters
7. 3 decimeters = 30 centimeters
8. 4 meters < 450 centimeters
9. 90 centimeters > 9 millimeters

Describe the length in meters. Write your answer as a fraction and as a decimal.

10. 43 centimeters = $\frac{43}{100}$ or 0.43 meter
11. 6 decimeters = $\frac{6}{10}$ or 0.6 meter
12. 8 centimeters = $\frac{8}{100}$ or 0.08 meter
13. 3 decimeters = $\frac{3}{10}$ or 0.3 meter

Problem Solving Real World

14. A flagpole is 4 meters tall. How many centimeters tall is the flagpole?

400 centimeters

15. A new building is 25 meters tall. How many decimeters tall is the building?

250 decimeters

© Houghton Mifflin Harcourt Publishing Company

Lesson Check (4.MD.1)

1. A pencil is 15 centimeters long. How many millimeters long is that pencil?

150 millimeters

2. John's father is 2 meters tall. How many centimeters tall is John's father?

200 centimeters

Spiral Review (4.NF.4b, 4.NF.7, 4.MD.4)

3. Bruce reads for $\frac{3}{4}$ hour each night. How long will he read in 4 nights?

$\frac{12}{4}$ hours

4. Mark jogged 0.6 mile. Caroline jogged 0.49 mile. Write an inequality to compare the distances they jogged.

Possible answer:
$0.6 > 0.49$

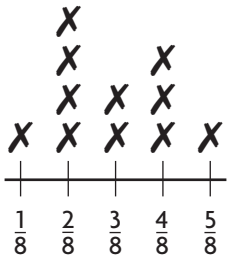

Use the line plot for 5 and 6.

5. How many lawns were mowed?

11 lawns

Gasoline Used to Mow Lawns in May (in Gallons)

6. What is the difference between the greatest amount and least amount of gasoline used to mow lawns?

Possible answer:
$\frac{4}{8}$ gallon

© Houghton Mifflin Harcourt Publishing Company

Name _____

Metric Units of Mass and Liquid Volume

COMMON CORE STANDARDS—4.MD.1 4.MD.2 *Solve problems involving measurement and conversion of measurements from a larger unit to a smaller unit.*

Complete.

1. 5 liters = 5,000 milliliters

Think: 1 liter = 1,000 milliliters, so 5 liters = 5 × 1,000 milliliters, or 5,000 milliliters

2. 3 kilograms = 3,000 grams
3. 8 liters = 8,000 milliliters
4. 7 kilograms = 7,000 grams
5. 9 liters = 9,000 milliliters
6. 2 liters = 2,000 milliliters
7. 6 kilograms = 6,000 grams

Compare using <, >, or =.

8. 8 kilograms > 850 grams
9. 3 liters < 3,500 milliliters
10. 1 kilogram = 1,000 grams
11. 5 liters > 520 milliliters

Problem Solving Real World

12. Kenny buys four 1-liter bottles of water. How many milliliters of water does Kenny buy?

4,000 milliliters

13. Mrs. Jones bought three 2-kilogram packages of flour. How many grams of flour did she buy?

6,000 grams

14. Colleen bought 8 kilograms of apples and 2.5 kilograms of pears. How many more grams of apples than pears did she buy?

5,500 grams

15. Dave uses 500 milliliters of juice for a punch recipe. He mixes it with 2 liters of ginger ale. How many milliliters of punch does he make?

2,500 milliliters

© Houghton Mifflin Harcourt Publishing Company

Lesson Check (4.MD.1, 4.MD.2)

1. During his hike, Milt drank 1 liter of water and 1 liter of sports drink. How many milliliters of liquid did he drink?

2,000 milliliters

2. Larinda cooked a 4-kilogram roast. The roast left over after the meal weighed 3 kilograms. How many grams of roast were eaten during that meal?

1,000 grams

Spiral Review (4.MD.1, 4.MD.6, 4.G.1)

3.

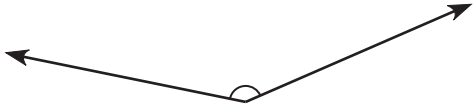

Use a protractor to find the angle measure.

145°

4.

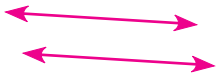

Draw a pair of parallel lines.

Possible answer:

5. Carly bought 3 pounds of birdseed. How many ounces of birdseed did she buy?

48 ounces

6. A door is 8 decimeters wide. How wide is the door in centimeters?

80 centimeters

© Houghton Mifflin Harcourt Publishing Company

Name _____

Units of Time

COMMON CORE STANDARD—4.MD.1
Solve problems involving measurement and conversion of measurements from a larger unit to a smaller unit.

Complete.

1. 6 minutes = 360 seconds

Think: 1 minute = 60 seconds, so 6 minutes = 6 × 60 seconds, or 360 seconds

2. 5 weeks = 35 days
3. 3 years = 156 weeks
4. 9 hours = 540 minutes
5. 9 minutes = 540 seconds
6. 5 years = 60 months
7. 7 days = 168 hours

Compare using <, >, or =.

8. 2 years > 14 months
9. 3 hours < 300 minutes
10. 2 days = 48 hours
11. 6 years > 300 weeks
12. 4 hours < 400 minutes
13. 5 minutes = 300 seconds

Problem Solving Real World

14. Jody practiced a piano piece for 500 seconds. Bill practiced a piano piece for 8 minutes. Who practiced longer? **Explain.**

Jody; 8 minutes is 8 × 60 = 480 seconds, which is less than 500 seconds.

15. Yvette's younger brother just turned 3 years old. Fred's brother is now 30 months old. Whose brother is older? **Explain.**

Yvette's; 3 years is 3 × 12 = 36 months, which is more than 30 months.

© Houghton Mifflin Harcourt Publishing Company

Lesson Check (4.MD.1)

1. Glen rode his bike for 2 hours. For how many minutes did Glen ride his bike?

120 minutes

2. Tina says that vacation starts in exactly 4 weeks. In how many days does vacation start?

28 days

Spiral Review (4.NF.3b, 4.NF.5, 4.MD.1, 4.MD.2)

3. Kayla bought $\frac{9}{4}$ pounds of apples. What is that weight as a mixed number?

$2\frac{1}{4}$ pounds

4. Judy, Jeff, and Jim each earned $5.40 raking leaves. How much did they earn together?

$16.20

5. Melinda rode her bike $\frac{54}{100}$ mile to the library. Then she rode $\frac{4}{10}$ mile to the store. How far did Melinda ride her bike in all? Write your answer as a decimal.

0.94 mile

6. One day, the students drank 60 quarts of milk at lunch. How many pints of milk did the students drink?

120 pints

© Houghton Mifflin Harcourt Publishing Company

Name _____

Problem Solving • Elapsed Time

COMMON CORE STANDARD—4.MD.2
Solve problems involving measurement and conversion of measurements from a larger unit to a smaller unit.

Read each problem and solve.

1.

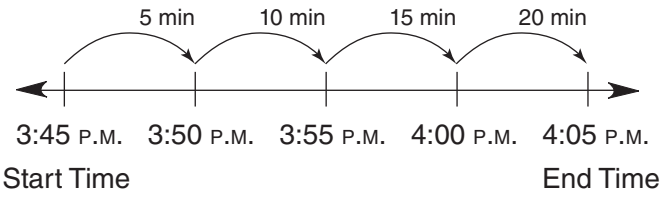

Molly started her piano lesson at 3:45 P.M. The lesson lasted 20 minutes. What time did the piano lesson end?

Think: What do I need to find?
How can I draw a diagram to help?

4:05 P.M.

2. Brendan spent 24 minutes playing a computer game. He stopped playing at 3:55 P.M and went outside to ride his bike. What time did he start playing the computer game?

3:31 P.M.

3. Aimee's karate class lasts 1 hour and 15 minutes and is over at 5:00 P.M. What time does Aimee's karate class start?

3:45 P.M.

4. Mr. Giarmo left for work at 7:15 A.M. Twenty-five minutes later, he arrived at his work. What time did Mr. Giarmo arrive at his work?

7:40 A.M.

5. Ms. Brown's flight left at 9:20 A.M. Her plane landed 1 hour and 23 minutes later. What time did her plane land?

10:43 A.M.

© Houghton Mifflin Harcourt Publishing Company

Lesson Check (4.MD.2)

1. Bobbie went snowboarding with friends at 10:10 A.M. They snowboarded for 1 hour and 43 minutes, and then stopped to eat lunch. What time did they stop for lunch?

11:53 A.M

2. The Cain family drove for 1 hour and 15 minutes and arrived at their camping spot at 3:44 P.M. What time did the Cain family start driving?

2:29 P.M.

Spiral Review (4.NF.4b, 4.NF.5, 4.MD.1, 4.MD.2)

3. A praying mantis can grow up to 15 centimeters long. How long is this in millimeters?

150 millimeters

4. Thom's minestrone soup recipe makes 3 liters of soup. How many milliliters of soup is this?

3,000 milliliters

5. Stewart walks $\frac{2}{3}$ mile each day. List three multiples of $\frac{2}{3}$.

Possible answer:
$\frac{4}{3}, \frac{6}{3}, \frac{8}{3}$

6. Angelica colored in 0.60 of the squares on her grid. Write 0.60 as tenths in fraction form.

$\frac{6}{10}$

© Houghton Mifflin Harcourt Publishing Company

Name _____

Mixed Measures

COMMON CORE STANDARD—4.MD.2
Solve problems involving measurement and conversion of measurements from a larger unit to a smaller unit.

Complete.

1. 8 pounds 4 ounces = 132 ounces

Think: 8 pounds = 8 × 16 ounces, or 128 ounces.
128 ounces + 4 ounces = 132 ounces

2. 5 weeks 3 days = 38 days
3. 4 minutes 45 seconds = 285 seconds
4. 4 hours 30 minutes = 270 minutes
5. 3 tons 600 pounds = 6,600 pounds
6. 6 pints 1 cup = 13 cups
7. 7 pounds 12 ounces = 124 ounces

Add or subtract.

8. 9 gal 1 qt
   + 6 gal 1 qt
   15 gal 2 qt

9. 12 lb 5 oz
   − 7 lb 10 oz
   4 lb 11 oz

10. 8 hr 3 min
    + 4 hr 12 min
    12 hr 15 min

Problem Solving Real World

11. Michael's basketball team practiced for 2 hours 40 minutes yesterday and 3 hours 15 minutes today. How much longer did the team practice today than yesterday?

    35 minutes

12. Rhonda had a piece of ribbon that was 5 feet 3 inches long. She removed a 5-inch piece to use in her art project. What is the length of the piece of ribbon now?

    4 feet 10 inches

© Houghton Mifflin Harcourt Publishing Company

Lesson Check (4.MD.2)

1. Marsha bought 1 pound 11 ounces of roast beef and 2 pounds 5 ounces of corned beef. How much more corned beef did she buy than roast beef?

10 ounces

2. Theodore says there are 2 weeks 5 days left in the year. How many days are left in the year?

19 days

Spiral Review (4.NF.7, 4.MD.1, 4.MD.2, 4.G.2)

3. On one grid, 0.5 of the squares are shaded. On another grid, 0.05 of the squares are shaded. Compare the shaded parts of the grids using $<$, $=$, or $>$.

Possible answer: $0.05 < 0.5$

4.

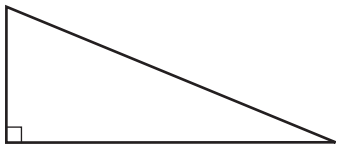

Classify the triangle shown below.

Possible answers: scalene; right

5. Sahil's brother is 3 years old. How many weeks old is his brother?

156 weeks

6. Sierra's swimming lessons last 1 hour 20 minutes. She finished her lesson at 10:50 A.M. At what time did her lesson start?

9:30 A.M

© Houghton Mifflin Harcourt Publishing Company

Name _____

Patterns in Measurement Units

COMMON CORE STANDARD—4.MD.1
Solve problems involving measurement and conversion of measurements from a larger unit to a smaller unit.

Each table shows a pattern for two customary units of time or volume. Label the columns of the table.

Possible answers are given.

1.

Gallons	Quarts
1	4
2	8
3	12
4	16
5	20

2.

Years	Months
1	12
2	24
3	36
4	48
5	60

3.

Pints	Cups
1	2
2	4
3	6
4	8
5	10

4.

Weeks	Days
1	7
2	14
3	21
4	28
5	35

Problem Solving Real World

Use the table for 5 and 6.

Possible answers are given.

?	?
1	10
2	20
3	30
4	40
5	50

5. Marguerite made the table to compare two metric measures of length. Name a pair of units Marguerite could be comparing.

Centimeters, Millimeters

6. Name another pair of metric units of length that have the same relationship.

Meters, Decimeters

© Houghton Mifflin Harcourt Publishing Company

Lesson Check (4.MD.1)

1. Joanne made a table to relate two units of measure. The number pairs in her table are 1 and 16, 2 and 32, 3 and 48, 4 and 64. What are the best labels for Joanne's table?

Pounds, Ounces

2. Cade made a table to relate two units of time. The number pairs in his table are 1 and 24, 2 and 48, 3 and 72, 4 and 96. What are the best labels for Cade's table?

Days, Hours

Spiral Review (4.NF.6, 4.MD.1, 4.MD.2, 4.MD.5a)

3. Anita has 2 quarters, 1 nickel, and 4 pennies. Write Anita's total amount as a fraction of a dollar.

$\frac{59}{100}$

4. The minute hand of a clock moves from 12 to 6. What describes the turn the minute hand makes?

$\frac{1}{2}$ turn

5. Roderick has a dog that has a mass of 9 kilograms. What is the mass of the dog in grams?

9,000 grams

6. Kari mixed 3 gallons 2 quarts of lemon-lime drink with 2 gallons 3 quarts of pink lemonade to make punch. How much more lemon-lime drink did Kari use than pink lemonade?

3 quarts

© Houghton Mifflin Harcourt Publishing Company